Cambridge International AS & A Level

Cambridge International Examinations
Cambridge International Advanced Subsidiary and Advanced Level

GEOGRAPHY **9696/31**

Paper 3 Advanced Human Options **October/November 2014**

INSERT

1 hour 30 minutes

READ THESE INSTRUCTIONS FIRST

This Insert contains all the Figures referred to in the questions.

This document consists of **5** printed pages and **3** blank pages.

DC (SJF/SW) 79746/4
© UCLES 2014

CAMBRIDGE International Examinations

[Turn over

https://xtremepape.rs/

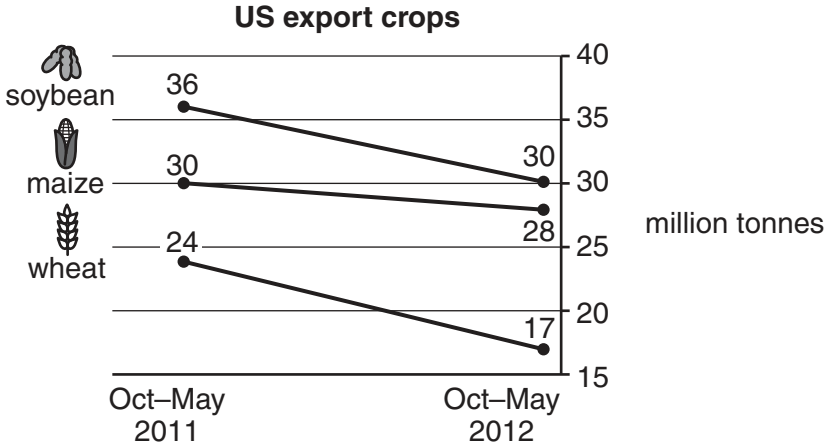

Fig. 1 for Question 1

Impact on selected export crops of drought in the USA, 2012

Fig. 1A

Price of US export crops, 2007–2012

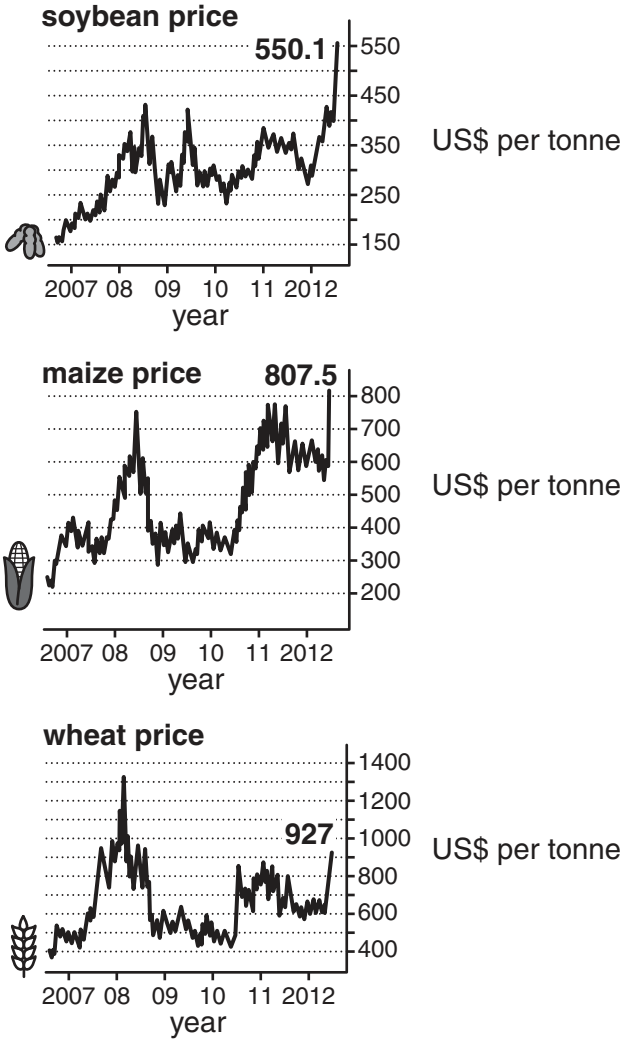

Fig. 1B

© UCLES 2014

https://xtremepape.rs/

Fig. 2 for Question 4

Leaflet about recycling waste, Sutherland, Scotland, UK

Reduce Reuse Recycle

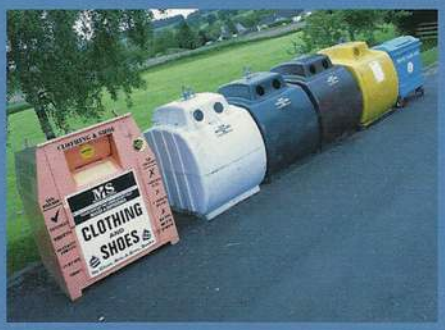

Recycling Facilities in Sutherland

Enabling householders to recycle their household waste

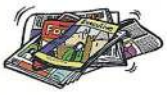

The material accepted at Recycling Points includes:

Paper

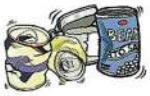

Newspapers, magazines, catalogues, telephone directories, office type paper, unwanted mail and greetings cards.

Food tins and drinks cans

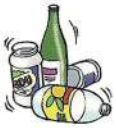

Please rinse out food tins.

Glass

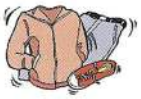

Glass bottles and jars – all colours.

Textiles and shoes

Please put in a carrier bag before placing in a textile bank.

https://xtremepape.rs/

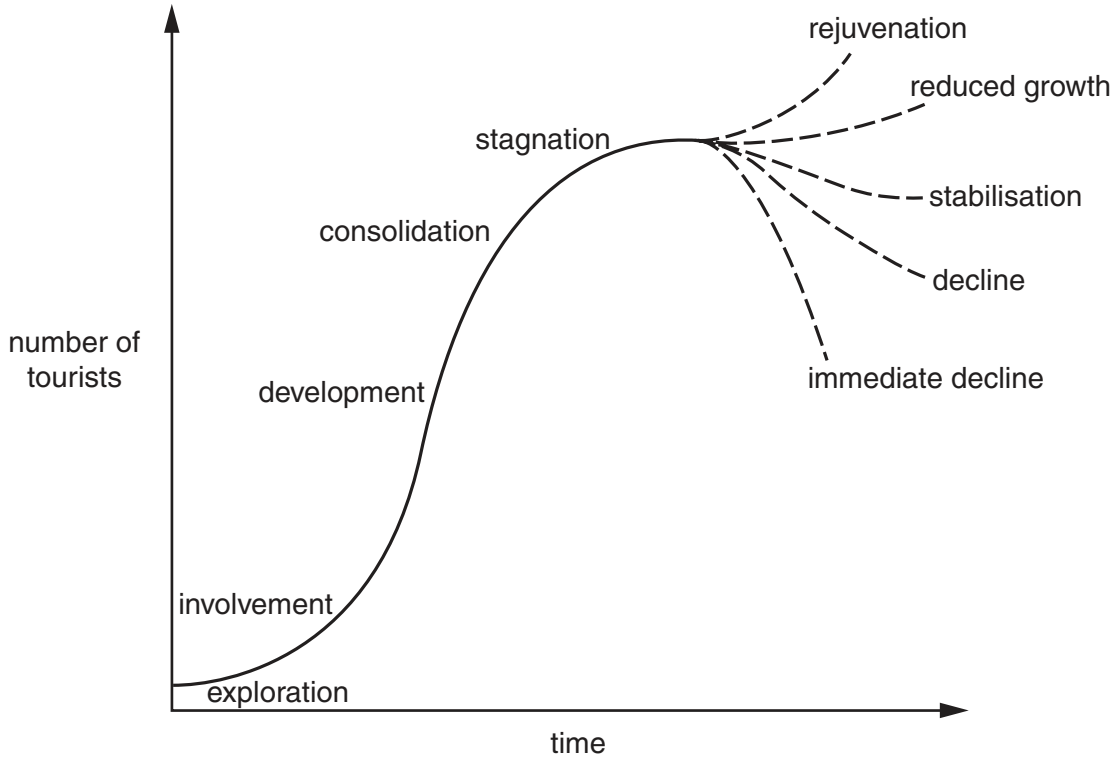

Fig. 3 for Question 6

Life cycle model of the development of resorts and tourist destinations

https://xtremepape.rs/

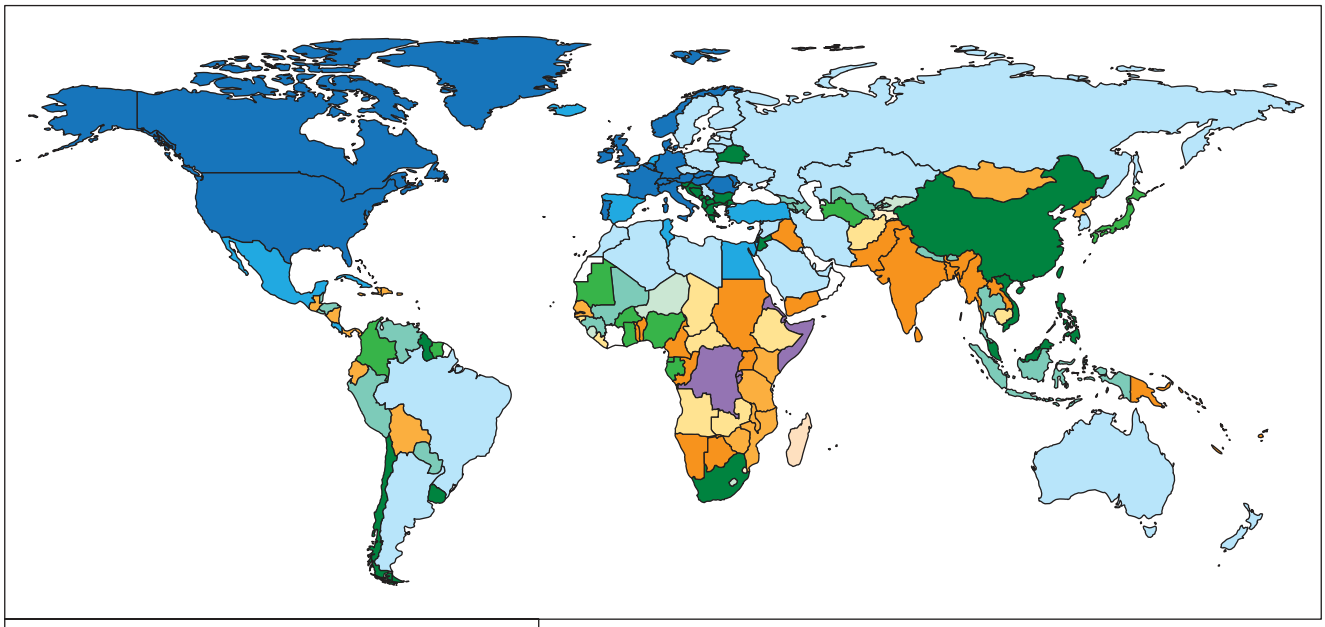

Fig. 4 for Question 7

Calories consumed per person per day, 2003–5

Key

calories consumed per person per day

- > 3400
- 3200 – 3400
- 3000 – 3199
- 2800 – 2999
- 2600 – 2799
- 2400 – 2599
- 2200 – 2399
- 2000 – 2199
- 1800 – 1999
- < 1800
- no data

© UCLES 2014

https://xtremepape.rs/

BLANK PAGE

https://xtremepape.rs/

BLANK PAGE

© UCLES 2014

https://xtremepape.rs/

BLANK PAGE

Copyright Acknowledgements:

Question 1 Fig. 1 © David Robertson; 'America's Heatwave Hits Farmers Across the Atlantic'; *The Times*; Times Newspapers Limited; 23 July 2012.
Question 4 Fig. 2 © *Recycling Facilities in Sutherland*; The Highland Council; June 2006.
Question 7 Fig. 4 © http://globalist.org.ua/eng/14467-world-food-consumption-in-calories-per-day-the-map.

Permission to reproduce items where third-party owned material protected by copyright is included has been sought and cleared where possible. Every reasonable effort has been made by the publisher (UCLES) to trace copyright holders, but if any items requiring clearance have unwittingly been included, the publisher will be pleased to make amends at the earliest possible opportunity.

Cambridge International Examinations is part of the Cambridge Assessment Group. Cambridge Assessment is the brand name of University of Cambridge Local Examinations Syndicate (UCLES), which is itself a department of the University of Cambridge.

© UCLES 2014

https://xtremepape.rs/